Zadanie nr 2

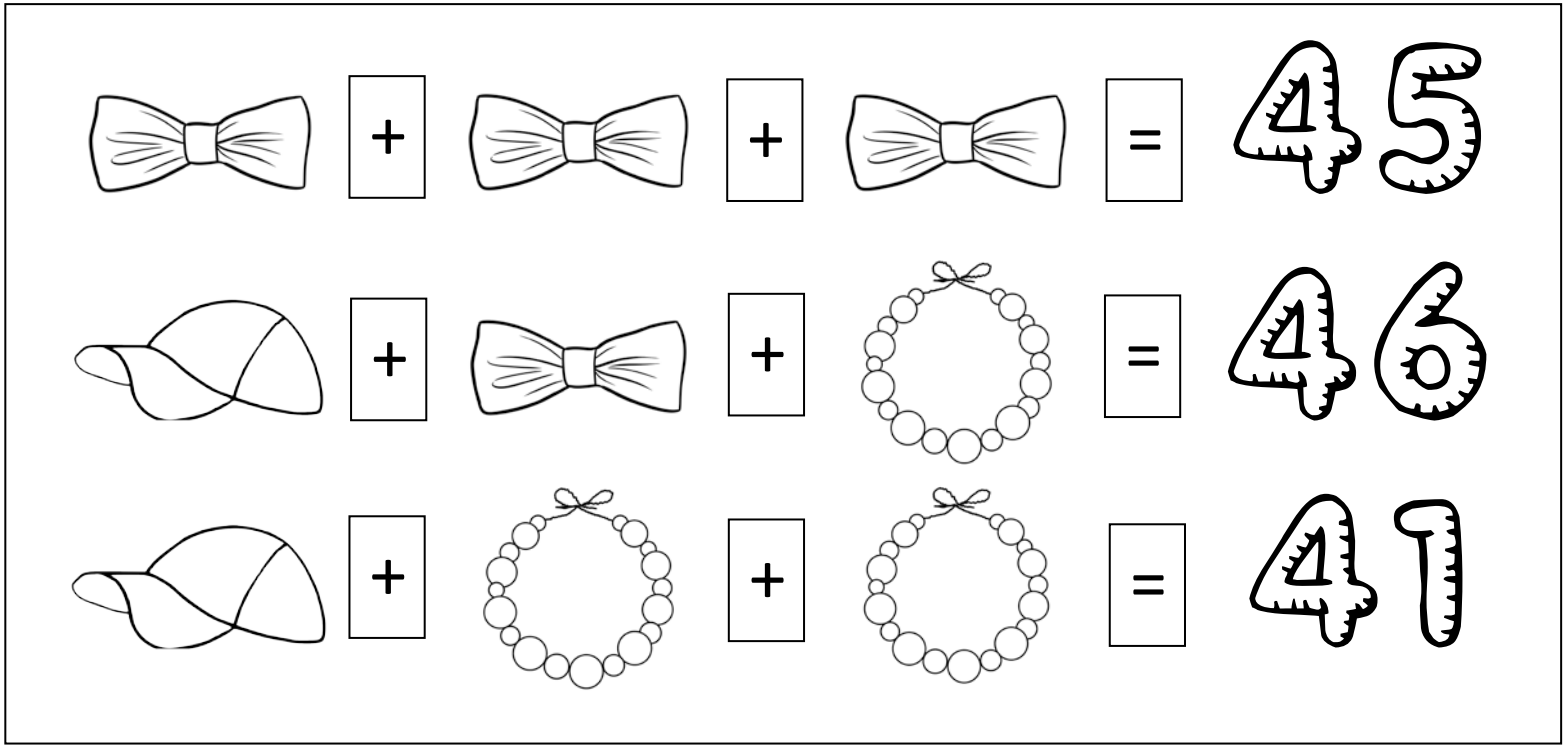

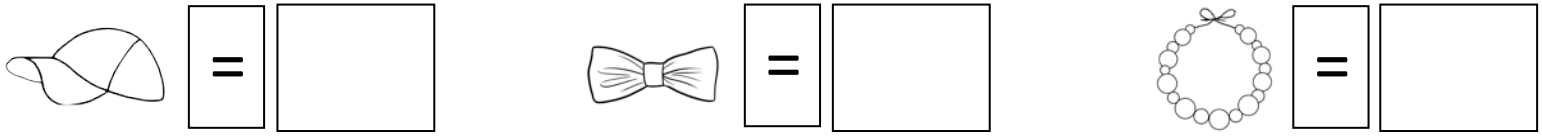

Każdy obrazek symbolizuje inną liczbę. Odgadnij, jakie to liczby, i wpisz je w okienka na dole strony.

Copyright©SuperKid.pl